YEAR 5 UNIT 4: KEYBOARDS I

KNOWLEDGE ORGANISER

NOTES ON THE KEYBOARD

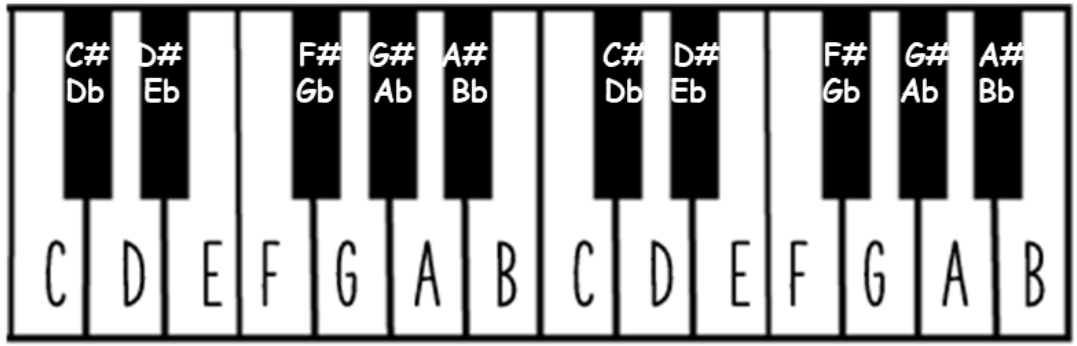

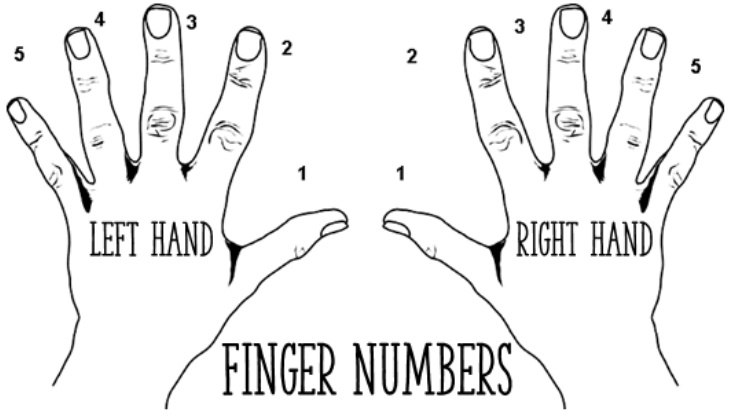

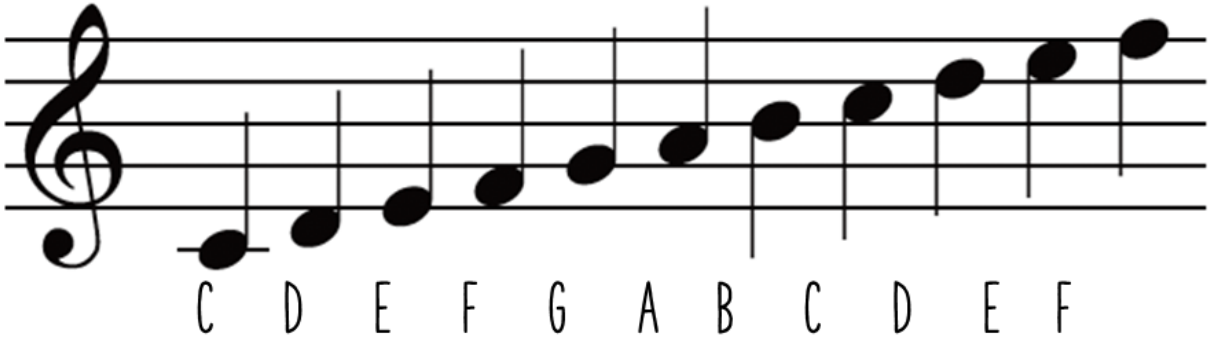

NOTES OF THE TREBLE STAFF

FINDING THE NOTES

The black keys are grouped as follows:

2 3 2 3 etc...

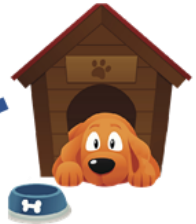

Find any group of <u>2</u> <u>black keys:</u> **we call this the KENNEL**

The <u>D</u>og (the note D) lives in the kennel! – **So the white note between the two black notes is always <u>D</u>.**

Because the notes are in <u>alphabetical order</u> (from A, B, C, D, E, F, G *(and repeat)* once we can find D – we can find all the other notes! It's simple! ☺

YEAR 5 UNIT 4: KEYBOARDS I

KNOWLEDGE ORGANISER

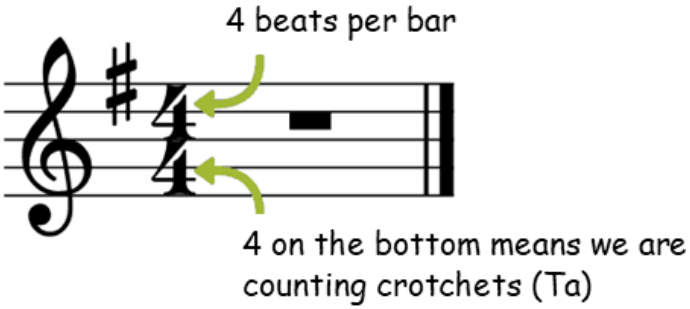

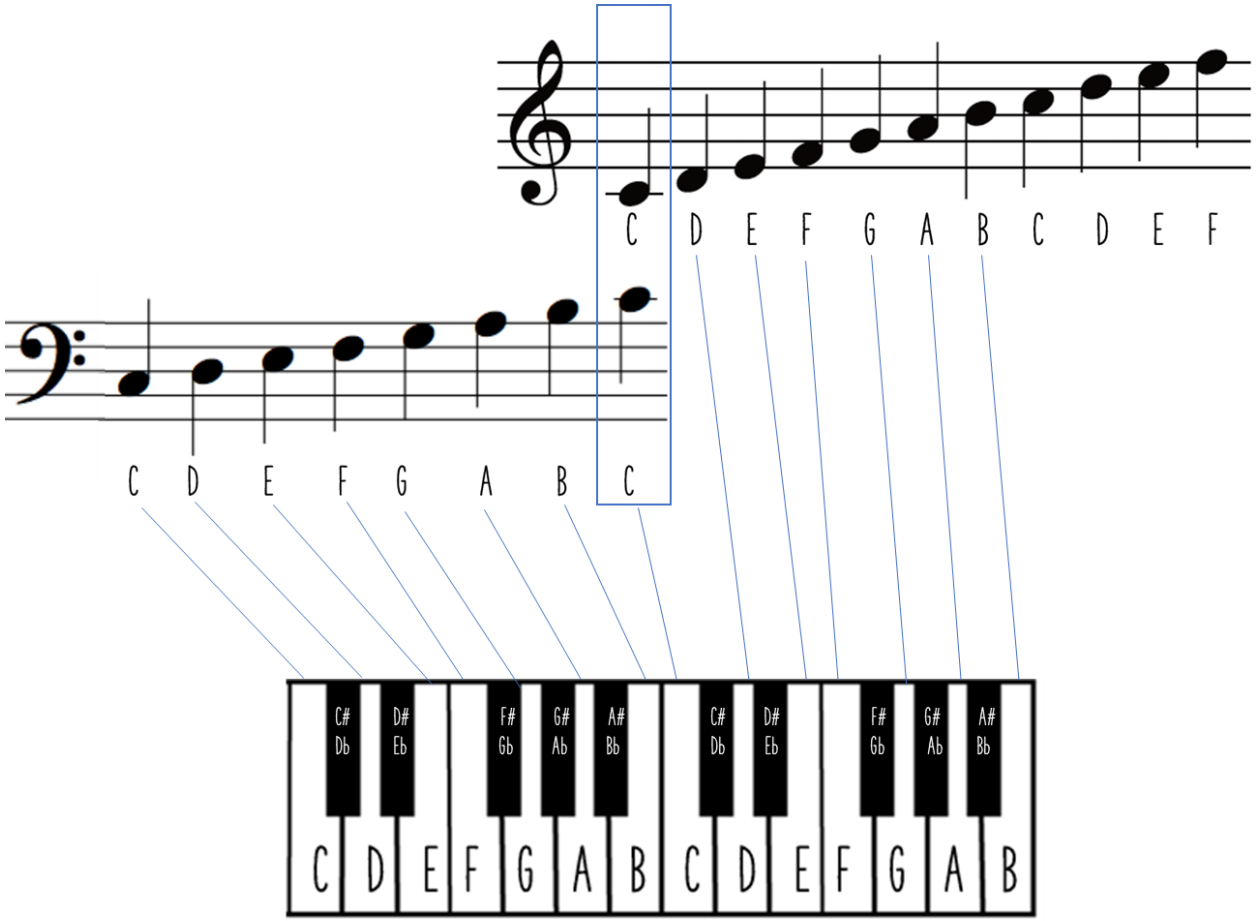

Time Signatures: Tell you how many beats are in each bar (the top number) and what sort of beats they are (the bottom number). For example:

TERM	DEFINITION
Staff/Stave 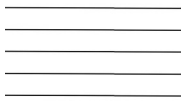	The five lines the music is notated on
Treble Clef 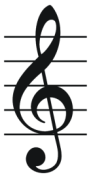	This symbol at the start of the stave indicates that the notes of the lines are (lowest to highest) E G B D F and the notes of the spaces are F A C E
Barline	These vertical lines split up the staff into groups of beats (the number of beats in each group or 'bar' is determined by the time signature) 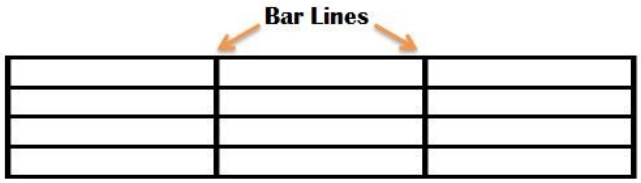